WORKSHEET

TABLES: ROWS & COLUMNS

Kevin, Tina and Mary each have a flower garden. The table below shows the amounts and types of flowers they are growing.

Kevin	**2**	**1**	**3**	**2**
Tina	**4**	**0**	**2**	**1**
Mary	**3**	**3**	**1**	**0**

1. How many do Kevin and Tina have all together? _____

2. How many flowers does Mary have in her garden? _____

3. How many do Kevin, Tina and Mary have all together? _____