Name _____ Date _____

Fraction Addition: Write the fraction amount below the colored in pictures. Then color in the total amount in the blank one and write the fraction under it.

1.

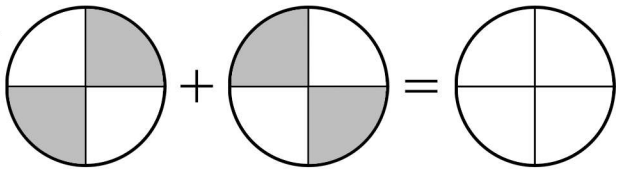

— + — = —

2.

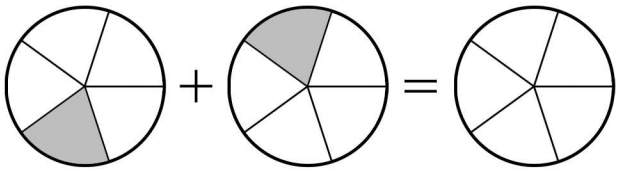

— + — = —

3.

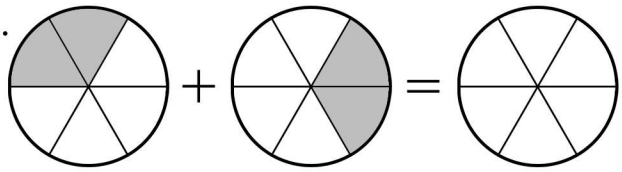

— + — = —

4.

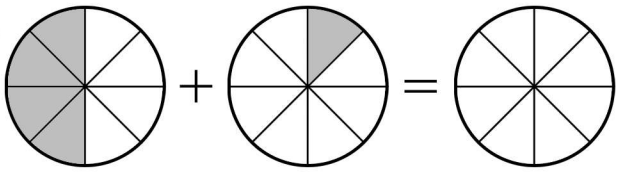

— + — = —

5.

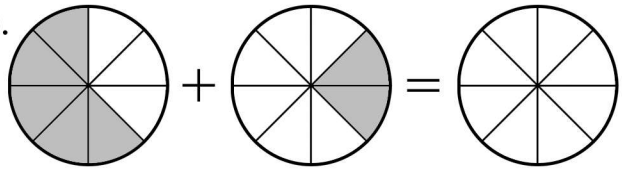

— + — = —

6.

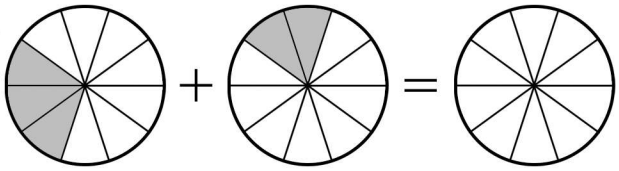

— + — = —

7.

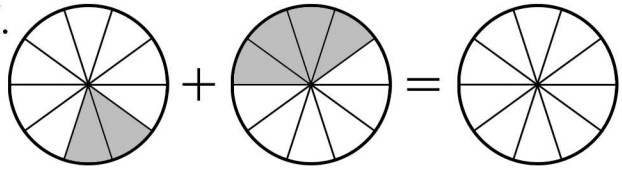

— + — = —

8.

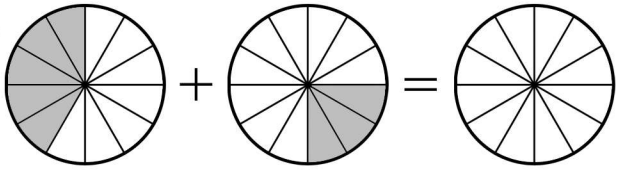

— + — = —

© ClayMaze LLC

Name _____ Date _____

Fraction Addition: Write the fraction amount below the colored in pictures. Then color in the total amount in the blank one and write the fraction under it.

1.

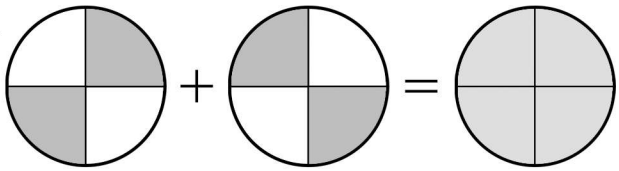

$\frac{2}{4} + \frac{2}{4} = \frac{4}{4}$

2.

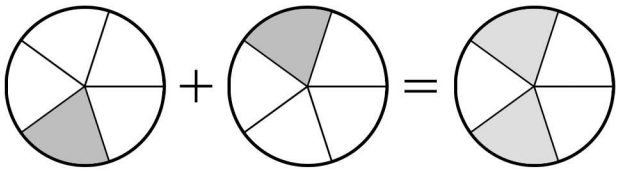

$\frac{1}{5} + \frac{1}{5} = \frac{2}{5}$

3.

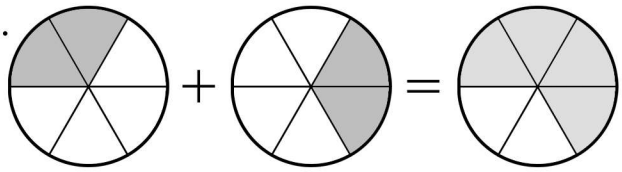

$\frac{2}{6} + \frac{2}{6} = \frac{4}{6}$

4.

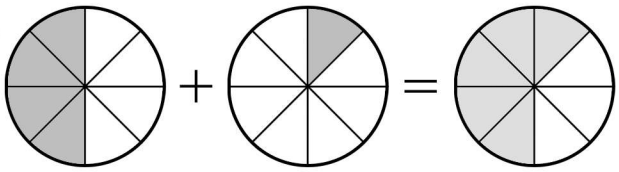

$\frac{4}{8} + \frac{1}{8} = \frac{5}{8}$

5.

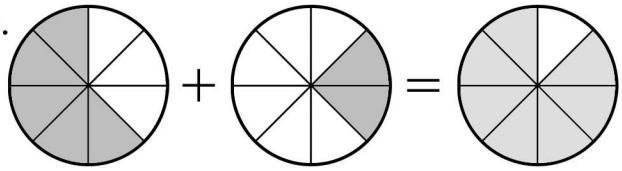

$\frac{5}{8} + \frac{2}{8} = \frac{7}{8}$

6.

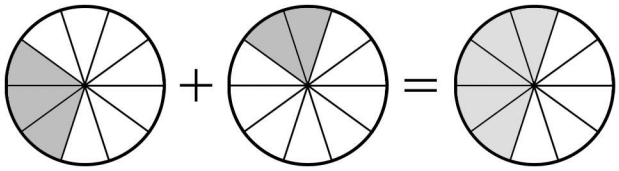

$\frac{3}{10} + \frac{2}{10} = \frac{5}{10}$

7.

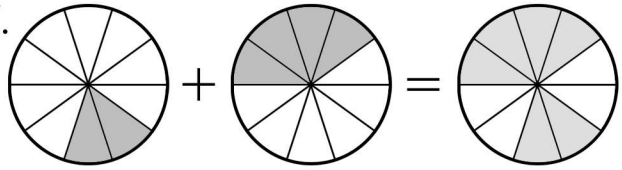

$\frac{2}{10} + \frac{4}{10} = \frac{6}{10}$

8.

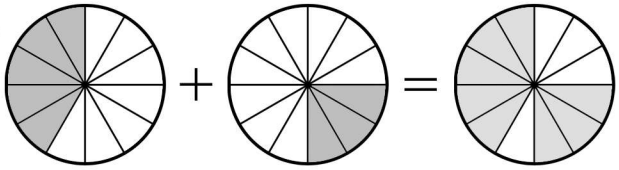

$\frac{5}{12} + \frac{3}{12} = \frac{8}{12}$

© ClayMaze LLC