Name _____ Date _____

Geometry: Find the Perimeter (Set 1)

Find the perimeters of the shapes below and. Write the units in your answers.

1)

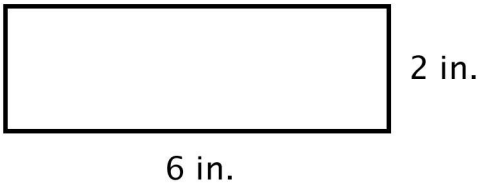

Rectangle

Perimeter: _____

2)

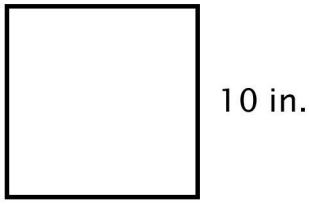

Square

Perimeter: _____

3)

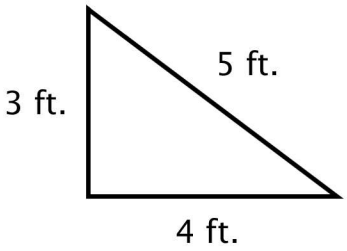

Triangle

Perimeter: _____

4)

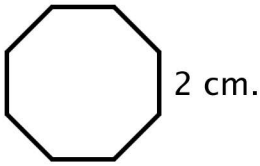

Octagon

Perimeter: _____

5)

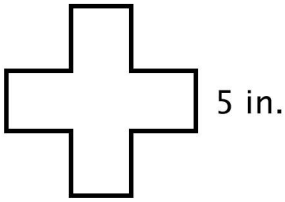

Cross (*All sides are the same length.*)

Perimeter: _____

6)

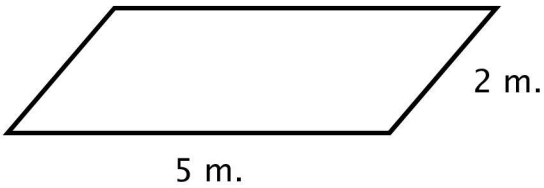

Parallelogram

Perimeter: _____

© ClayMaze LLC

Name _____ Date _____

Geometry: Find the Perimeter (Set 1)

Find the perimeters of the shapes below and. Write the units in your answers.

1)

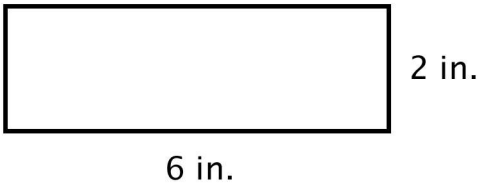

Rectangle

Perimeter: 16 in.

2)

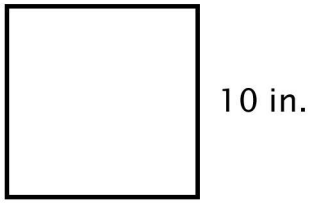

Square

Perimeter: 40 in.

3)

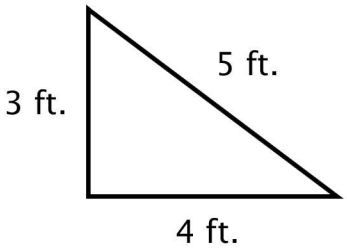

Triangle

Perimeter: 12 ft.

4)

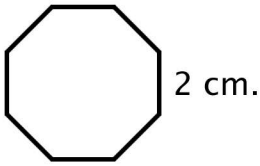

Octagon

Perimeter: 16 cm.

5)

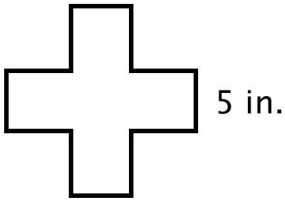

Cross (*All sides are the same length.*)

Perimeter: 60 in.

6)

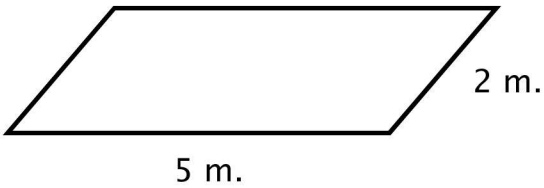

Parallelogram

Perimeter: 14 m.

© ClayMaze LLC