Name _____ Date _____

Geometry: Find the Perimeter (Set 2)

Find the perimeters of the shapes below and. Write the units in your answers.

1)

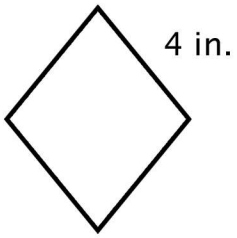

Rhombus

Perimeter: _____

2)

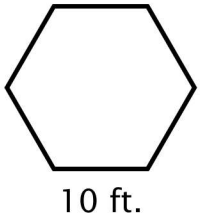

Hexagon

Perimeter: _____

3)

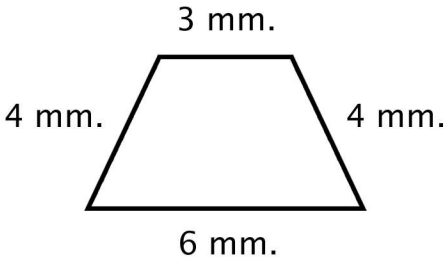

Trapezoid

Perimeter: _____

4)

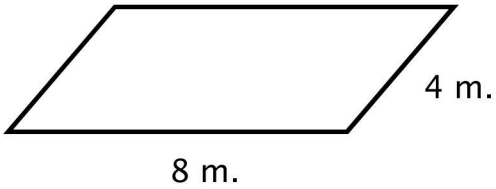

Parallelogram

Perimeter: _____

5)

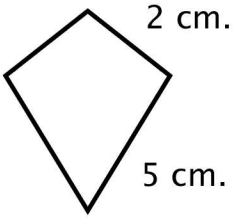

Kite

Perimeter: _____

6)

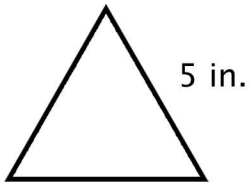

Equilateral Triangle

Perimeter: _____

© ClayMaze LLC

Name _____ Date _____

Geometry: Find the Perimeter (Set 2)

Find the perimeters of the shapes below and. Write the units in your answers.

---

1)

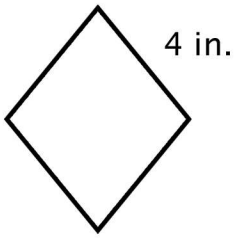

Rhombus

Perimeter: 16 in.

2)

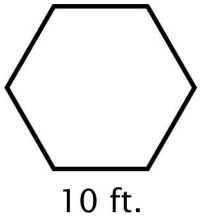

Hexagon

Perimeter: 60 ft.

3)

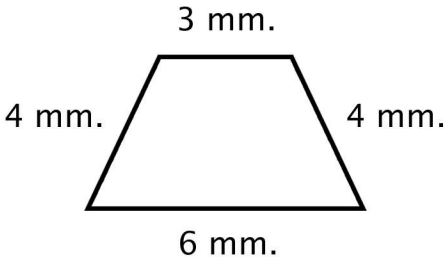

Trapezoid

Perimeter: 17 mm.

4)

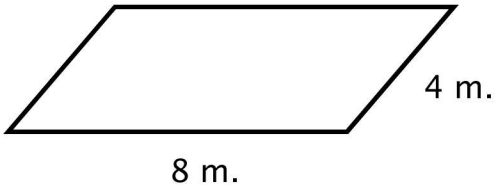

Parallelogram

Perimeter: 24 m.

5)

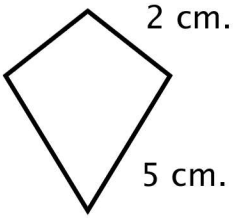

Kite

Perimeter: 14 cm.

6)

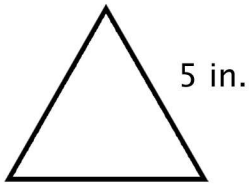

Equilateral Triangle

Perimeter: 15 in.

© ClayMaze LLC